Ime: _____

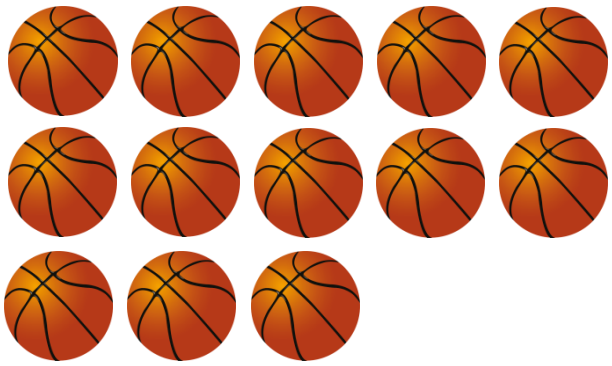

Prebroji. Zaokruži koliko ima.

11 12

13 14

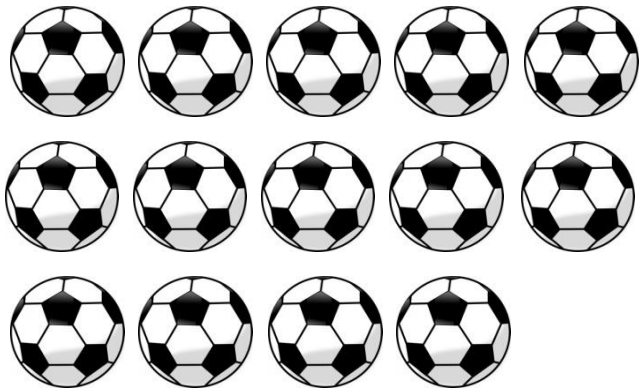

14 12

15 13

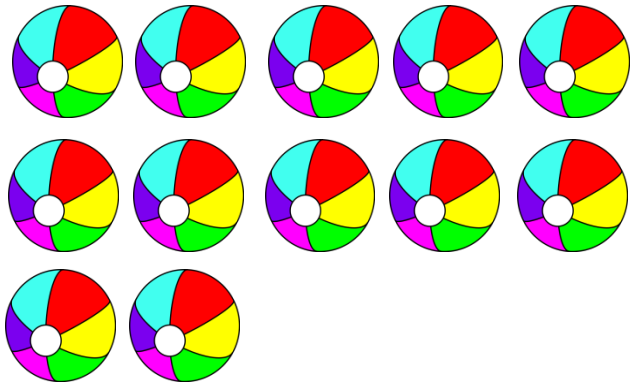

13 11

14 12

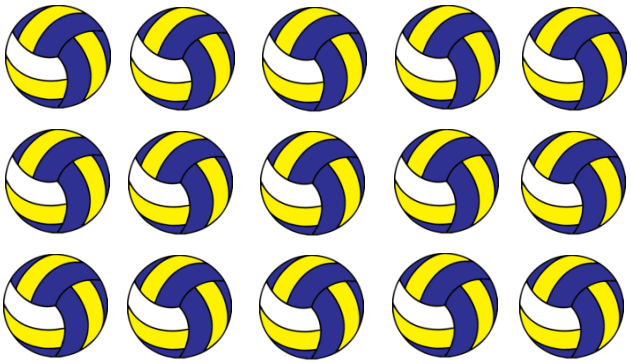

14 15

13 12