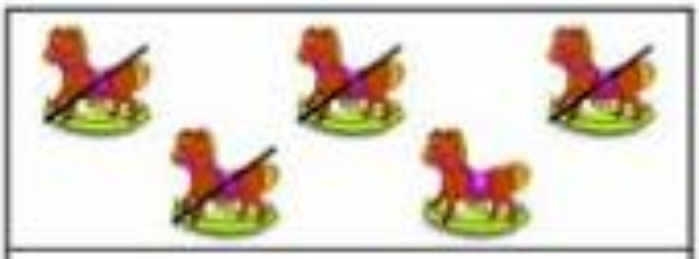

ZADATAK:Izračunaj!

5 - 4 = ____

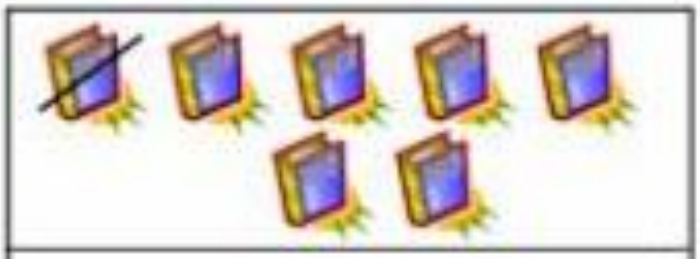

7 - 1 = ____

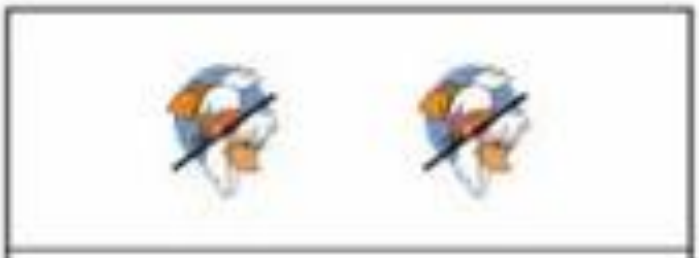

2 - 2 = ____

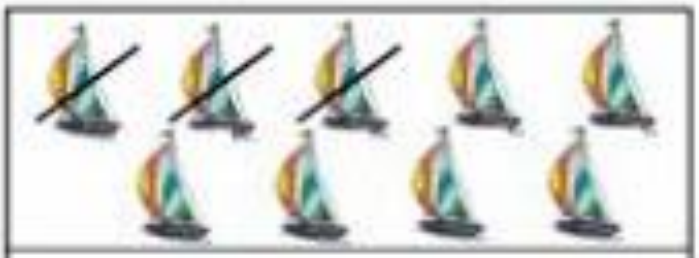

9 - 3 = ____

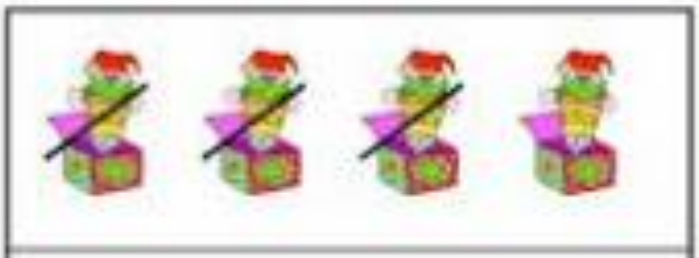

4 - 3 = ____

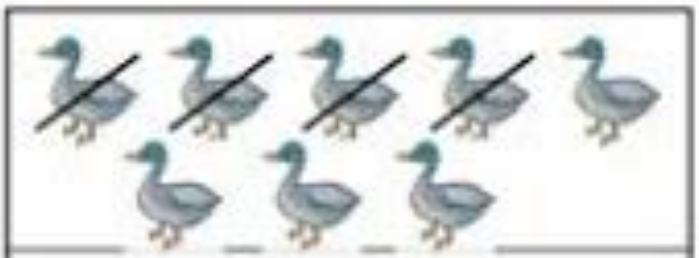

8 - 4 = ____

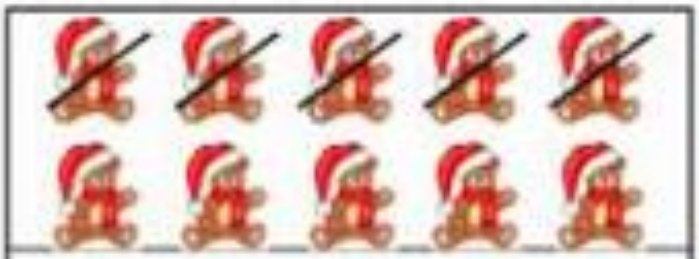

10 - 5 = ____

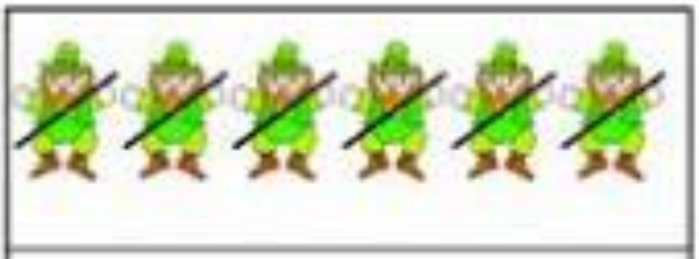

6 - 6 = ____

Copyright© 2014 SchoolExpress