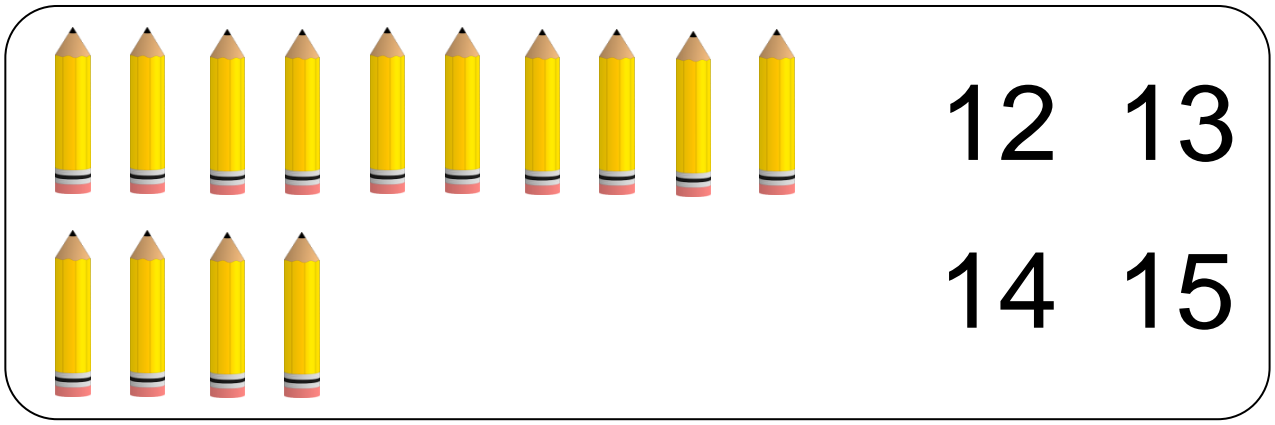

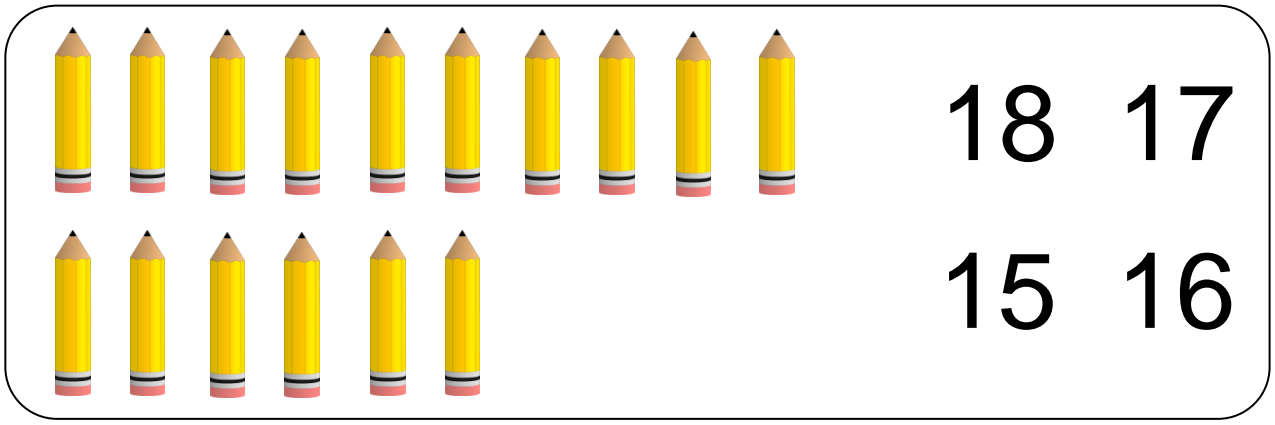

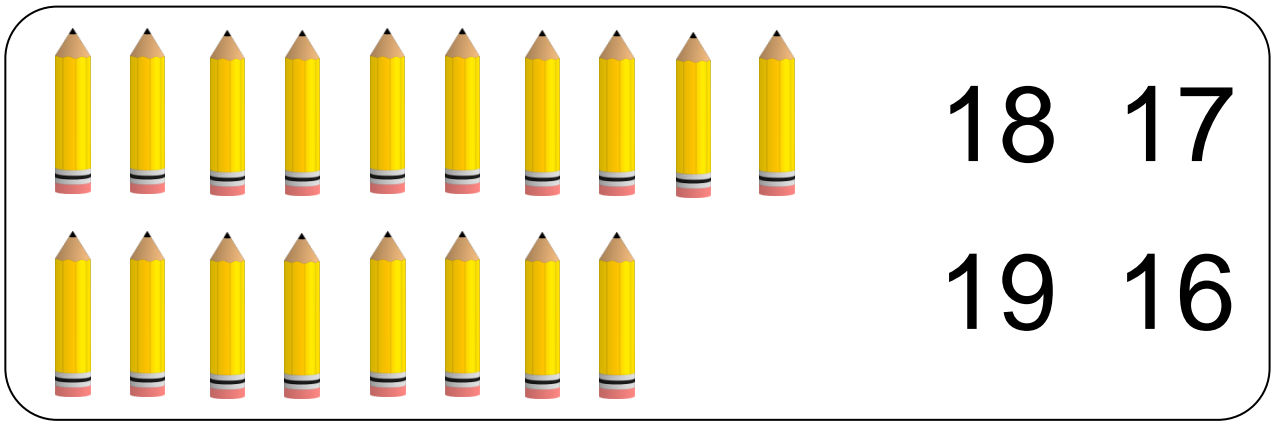

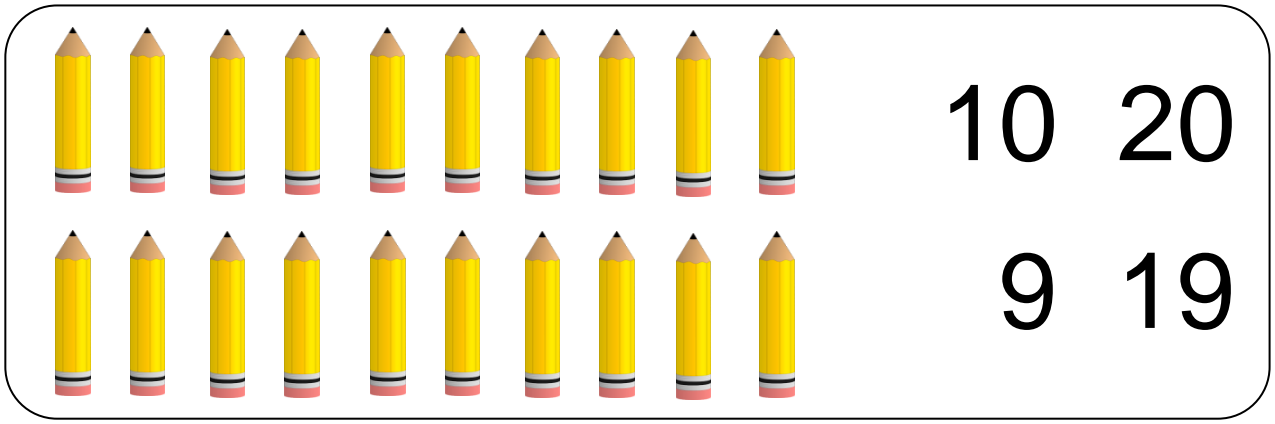

Prebroji. Zaokruži koliko ima.