Razlomak kao dio cijelog

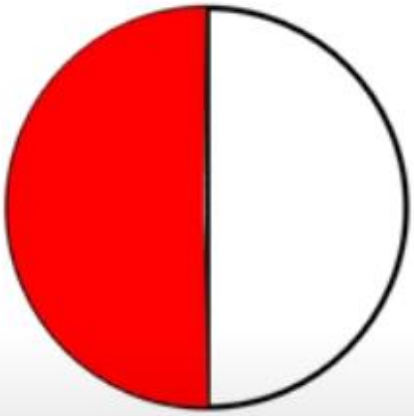

jedna polovina

$$\frac{1}{2}$$

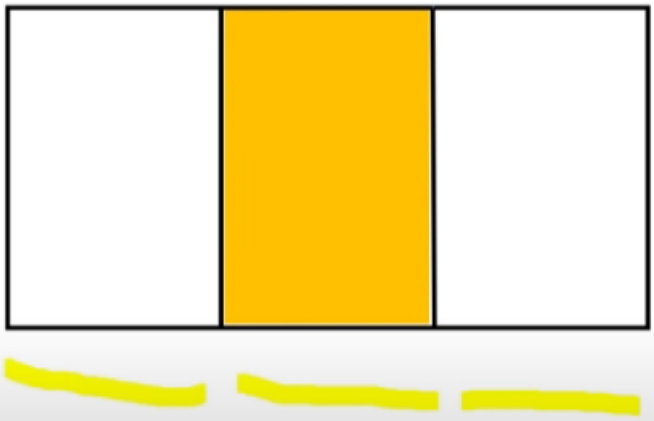

jedna trećina

$$\frac{1}{3}$$

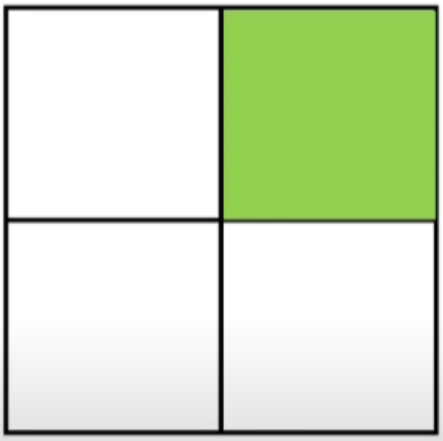

jedna četvrtina

$$\frac{1}{4}$$

Koliki dio lika je obojan?

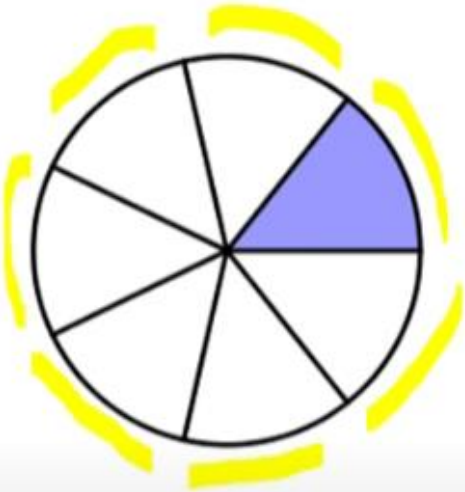

jedna sedmina

$$\frac{1}{7}$$